MCEECDYA
Ministerial Council for Education,
Early Childhood Development and Youth Affairs

NATIONAL ASSESSMENT PROGRAM
LITERACY AND NUMERACY

NUMERACY

YEAR
5
2010

0:50 Time available for students to complete test: 50 minutes

Use 2B or HB pencil **only**

© ACARA, on behalf of the Ministerial Council for Education, Early Childhood Development and Youth Affairs, 2010.

Shade one bubble.

1

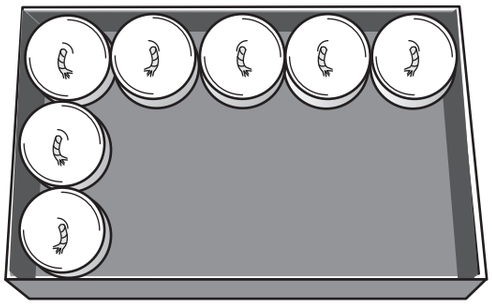

Tom starts to put candles next to each other in a box.

How many candles will fit in the box **altogether**?

7 ⬭ 8 ⬭ 13 ⬭ 15 ⬭

2

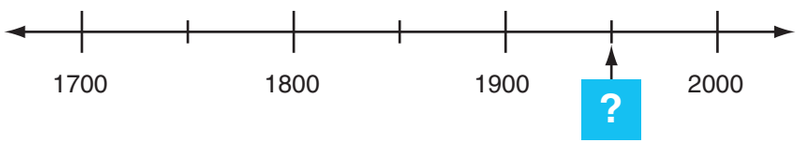

Here is a timeline in years.

What year is the arrow pointing to?

1905 ⬭ 1910 ⬭ 1950 ⬭ 2050 ⬭

3

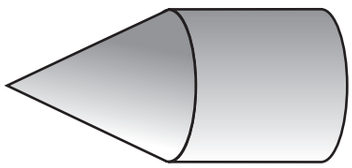

Steve joined two blocks together to make this object.

He used a cone and a

- ⬭ cube.
- ⬭ cylinder.
- ⬭ square pyramid.
- ⬭ rectangular prism.

© MCEECDYA 2010

4 Which one of these equals 564?

Shade one bubble.

5 + 6 + 4	50 + 60 + 40	500 + 40 + 6	500 + 60 + 4
⬭	⬭	⬭	⬭

5

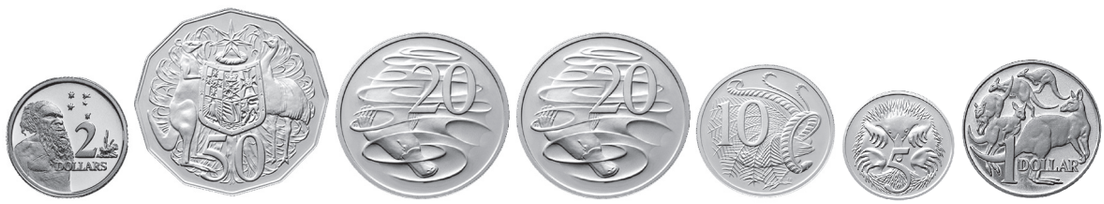

Gina has only these coins.

She buys a magazine for $1.95.

How much money does Gina have left?

$1.00	$1.10	$2.00	$2.10
⬭	⬭	⬭	⬭

6

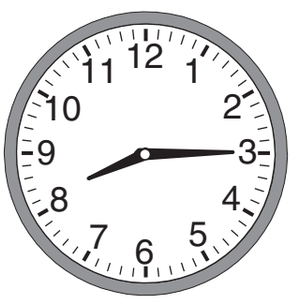

What time does this clock show?

3:08	3:40	8:03	8:15
⬭	⬭	⬭	⬭

© MCEECDYA 2010

7

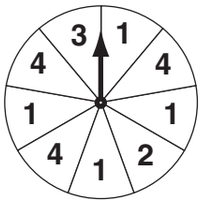

This spinner is used in a board game.

Shade one bubble.

Sanjay spins the arrow.

On which number is the arrow **most** likely to stop?

1 **2** **3** **4**

8

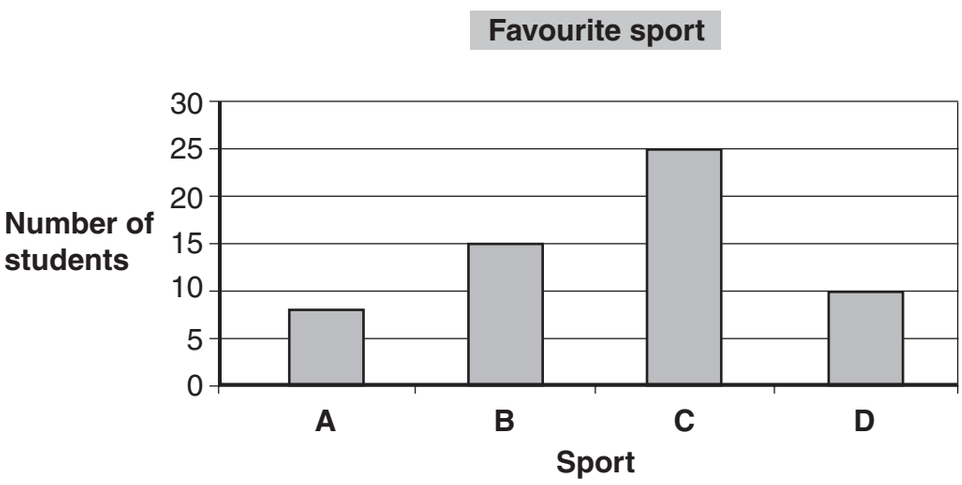

Some students chose their favourite sport.
They made a graph.

- Swimming was the **most** popular.
- Football was **more** popular than cricket.
- Netball was **less** popular than football.

Which column shows football on the graph?

A **B** **C** **D**

© MCEECDYA 2010

9

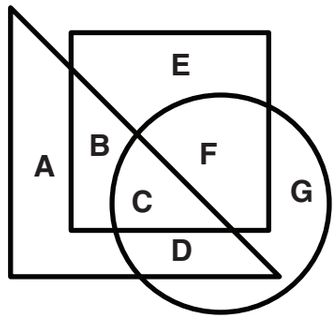

Which letter is in the square and also in the triangle, but **not** in the circle?

Write your answer in the box.

10

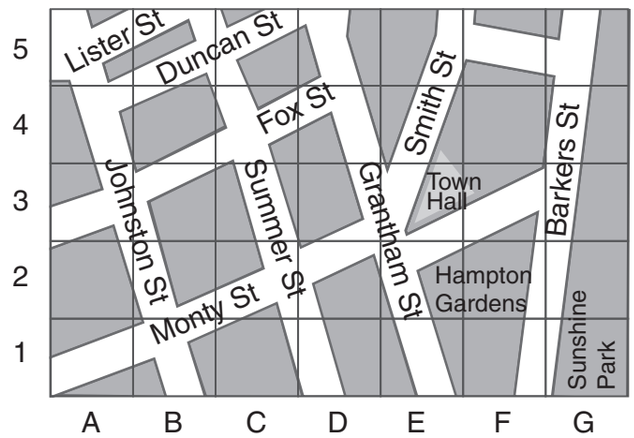

Rick and David met on the corner of two streets. The corner is in C4 on the map.

Shade one bubble.

On the corner of which two streets did Rick and David meet?

- Summer and Monty
- Grantham and Fox
- Duncan and Summer
- Summer and Fox

11

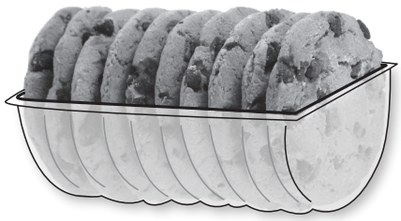

These biscuits are sold in packets of 10. Shelley wants to give one biscuit to each of her 27 classmates.

What is the **least** number of packets that Shelley needs?

1 2 3 4

© MCEECDYA 2010

12

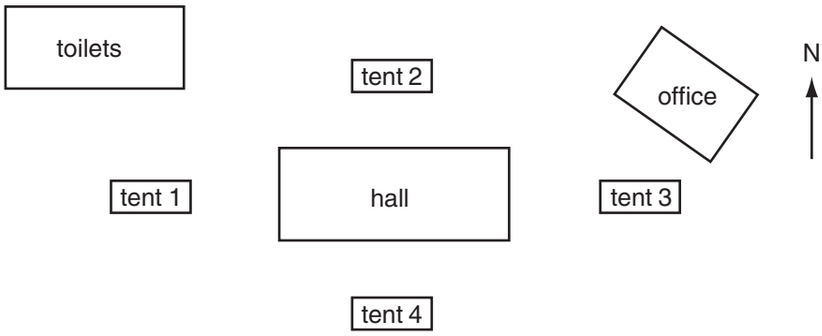

This is the plan of a school camp.

Shade one bubble.

Jarod walks from one of the tents and goes **west** to the Hall.

Which tent does he walk from?

- tent 1
- tent 2
- tent 3
- tent 4

13

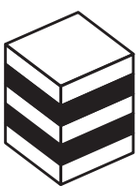

This lolly is made with equal layers.
The layers are white or black.

What fraction of the lolly is made of black layers?

- $\frac{2}{5}$
- $\frac{1}{2}$
- $\frac{2}{3}$
- $\frac{3}{5}$

14

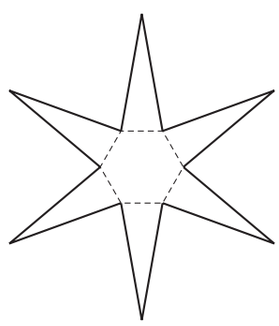

Angela made this net.

What 3D object will it make?

- hexagonal prism
- octagonal prism
- hexagonal pyramid
- octagonal pyramid

© MCEECDYA 2010

15

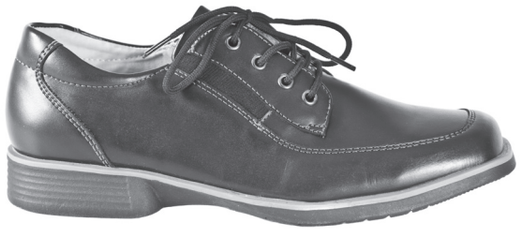

This is a picture of a shoe.

Shade one bubble.

Which of these is closest to the length of a **real** shoe?

- 5 cm
- 25 cm
- 75 cm
- 100 cm

16

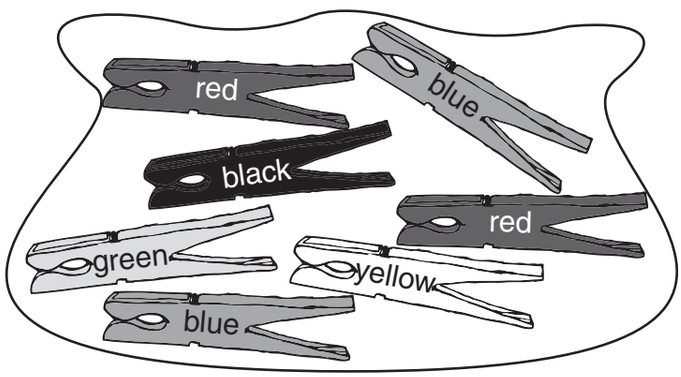

Jess takes 2 pegs out of this bag at the same time.

Which of these is **impossible**?

- a blue peg and a black peg
- a red peg and a red peg
- a green peg and a green peg
- a yellow peg and a black peg

17 Anne wants to find the answer to 1999 + 1476.

Which of these shows a way to get the **same** answer?

- 2000 + 1477
- 2000 + 1475
- 2005 + 1400
- 2005 + 1500

© MCEECDYA 2010

18

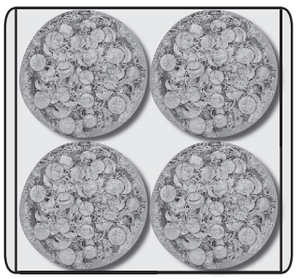

James makes 12 pizzas.
He puts 4 pizzas on trays like this.

Shade one bubble.

Which of these shows how James could work out the number of trays he needs?

12 ÷ 4 ⬭ 12 × 4 ⬭ 12 – 4 ⬭ 12 + 4 ⬭

19

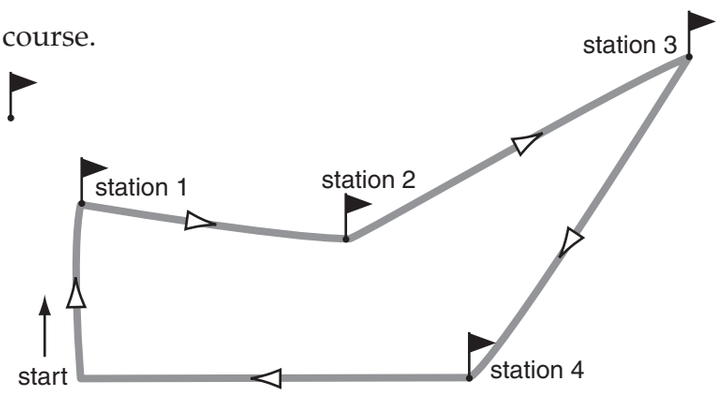

This is a map of a running course.

There are 4 drink stations.

At which drink station do the runners make the **greatest** change of direction?

station 1 ⬭ station 2 ⬭ station 3 ⬭ station 4 ⬭

20 A barbecue was held for 36 people.
There were 3 sausages for each person.

Write your answer in the box.

How many sausages were there altogether?

© MCEECDYA 2010

21

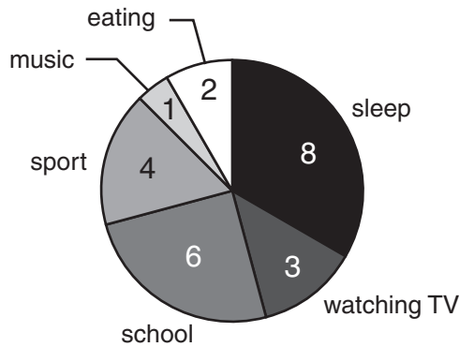

Hannah made a pie graph to show the number of hours she spent on different activities over 24 hours on Monday.

Shade one bubble.

Which information can be found using this pie graph?

The number of

- meals Hannah eats on this day.
- hours Hannah plays sport each week.
- hours Hannah watches TV on Tuesday.
- hours Hannah spends awake on this day.

22

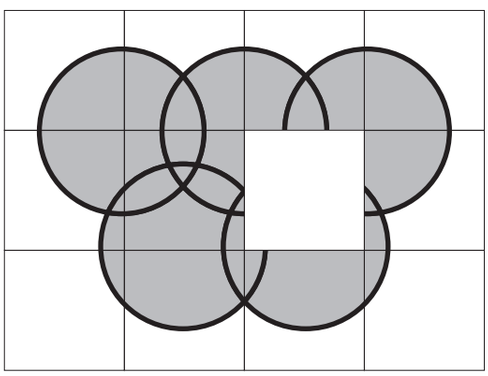

When the missing piece is put in this puzzle it shows 5 overlapping circles.

Which is the missing piece?

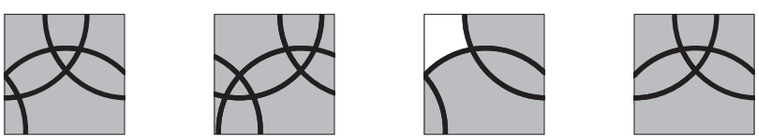

© MCEECDYA 2010

23 These babies were born on the same day.

Which baby has the greatest mass?

Shade one bubble.

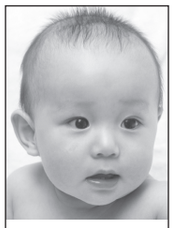

Simon
3.5 kg

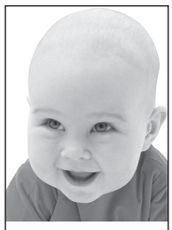

Georgia
3450 g

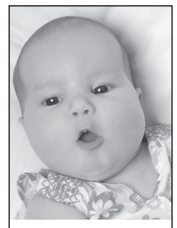

Mia
3.05 kg

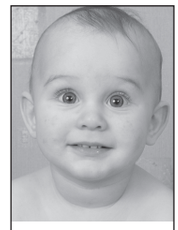

Oscar
3090 g

24

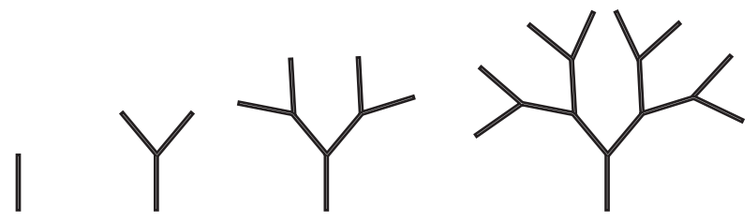

Lucy made 4 tree designs using sticks.
There is a pattern in the way the trees grow.

Tree 1
1 stick

Tree 2
3 sticks

Tree 3
7 sticks

Tree 4
15 sticks

Lucy continues the pattern in the same way.

How many sticks will Tree 5 have?

23 31 35 45

25 3.62 is equal to

- 0.3 + 0.6 + 0.2
- 3.0 + 0.6 + 0.2
- 3 + 0.6 + 0.02
- 3 + 0.06 + 0.02

© MCEECDYA 2010

26 Jenny is exactly 3 years old.
Her brother Ken is exactly 17 months old.

Shade one bubble.

How many months older than Ken is Jenny?

13 ⬭ 14 ⬭ 19 ⬭ 21 ⬭

27

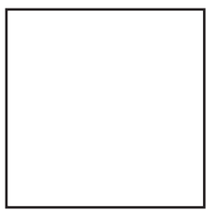

Sally has 4 tiles that are the same shape and size.
She puts them together without gaps or overlaps to cover this square.

What shape are Sally's tiles?

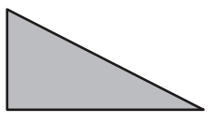
⬭

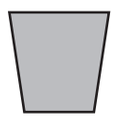
⬭

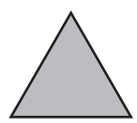
⬭

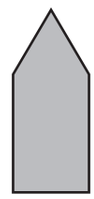
⬭

28

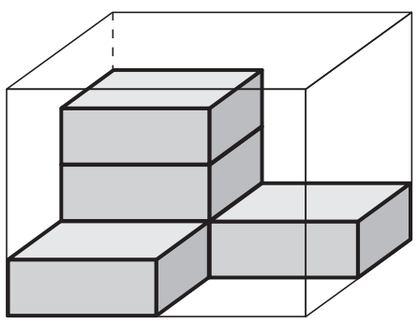

There are 5 small boxes in this carton, all of the same size.

Write your answer in the box.

How many small boxes can fit in the carton **altogether**?

© MCEECDYA 2010

29 Write a number in the box to make this number sentence correct.

Write your answer in the box.

24 + 15 > ☐ × 5

30

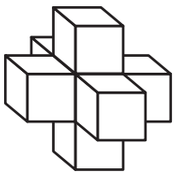

This 3D symmetrical object is made by joining cubes.
It is then painted.

How many faces are painted?

☐

31 The value of 31 × 49 is closest to

Shade one bubble.

1200	1300	1500	1600
⬭	⬭	⬭	⬭

32

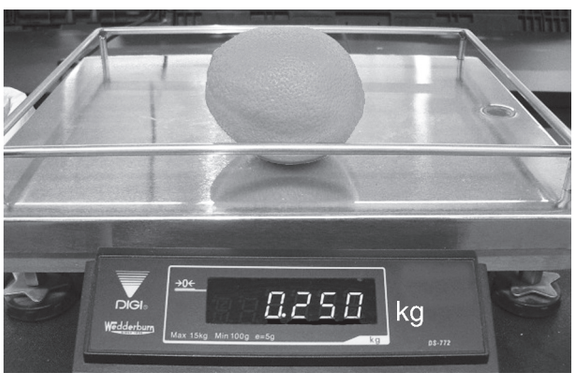

The price of oranges is $6 per kilogram (kg).

The cost of 10 oranges is closest to

- ⬭ $6
- ⬭ $15
- ⬭ $25
- ⬭ $60

© MCEECDYA 2010

33

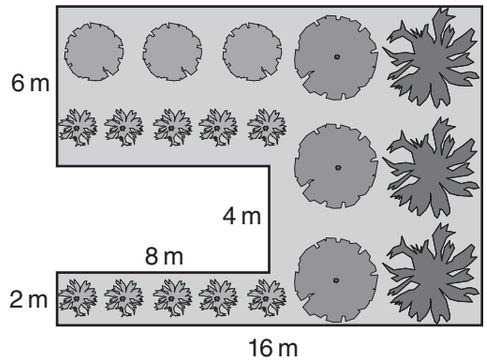

This is the plan of a garden.

Shade one bubble.

What is the perimeter of the garden?

36 m ⬭ 64 m ⬭ 68 m ⬭ 72 m ⬭

34 These are four number cards.

Write your answer in the boxes.

0	2	4	5

Use each card once to make this number sentence true.

☐☐☐ × ☐ = 2010

35 This grid shows the numbers from 1 to 24.
Mike has crossed off the number 1.

Write your answer in the box.

X	2	3	4	5	6	7	8	9	10
11	12	13	14	15	16	17	18	19	20
21	22	23	24						

He crosses off all the multiples of 2, then of 3 and then of 5.

How many numbers will still be showing on the grid? ☐

© MCEECDYA 2010

36 A meeting is held on the first Tuesday of each month.
There was a meeting held on 6 March.

Write your answer in the box.

What is the date of the April meeting?

April

37

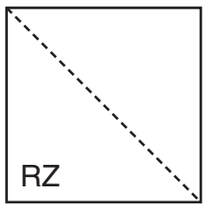

Ron paints these letters on a piece of paper.

Shade one bubble.

While the paint is still wet, he folds the paper along the dotted line.

When Ron unfolds the paper, what will it look like?

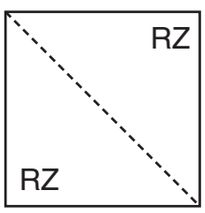

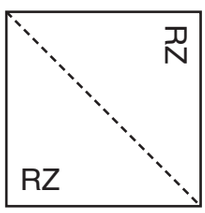

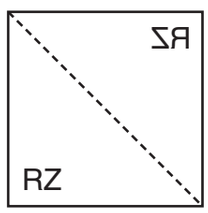

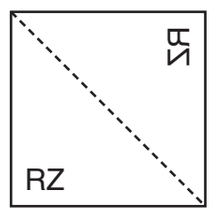

38 In a park, there are 5 wattle trees for every 7 gum trees.
There are 63 gum trees.

Write your answer in the box.

How many wattle trees are in the park?

© MCEECDYA 2010

39

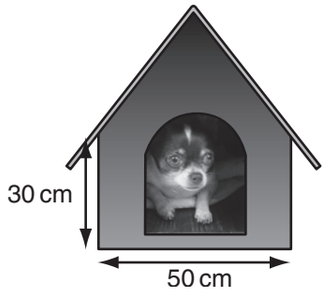

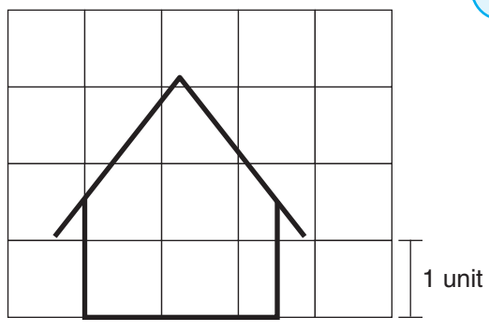

Max started to make a scaled drawing of his dog's kennel.

Write your answer in the box.

What scale is Max using for his picture?

One unit on the grid represents _____ cm.

40

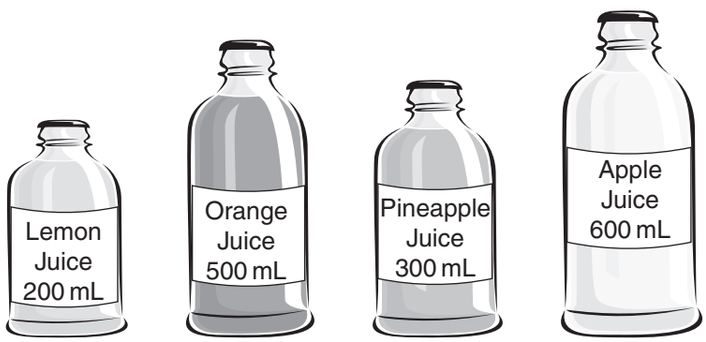

Nina mixes these different juices to make a 'Fruit Drink'.

Write your answers in the table.

She uses only full bottles and uses **at least one** of each juice.

How many full bottles of each juice does Nina use to make exactly 2 L of the 'Fruit Drink'?

Bottle of drink	Number of bottles
Lemon Juice	
Orange Juice	
Pineapple Juice	
Apple Juice	

STOP – END OF TEST

© MCEECDYA 2010

PRACTICE QUESTIONS

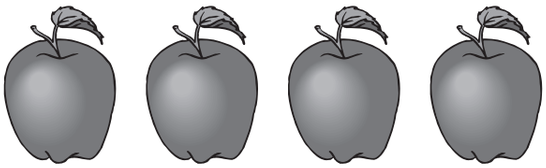

P1 How many apples are shown?

Shade one bubble.

3 4 5 6

P2 Twenty-seven can be written as

Write your answer in the boxes.

2	7

Seventy-six can be written as

P3 6 + 5 = _____

Write your answer in the box.

P4 How many legs does each animal have?

Write your answers in the table.

Animal	Number of legs
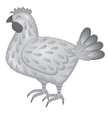	
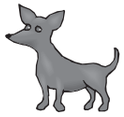	

© MCEECDYA 2010